GEOCLASS

Assignment 2

- Copy each shape on your geoboard.
- Copy again on your recording sheet.
- Find each angle that is LESS than a right angle, and mark with an **X** on your recording sheet.
- This is called an <u>ACUTE</u> angle.

1.

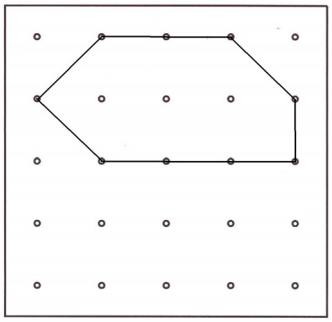

2

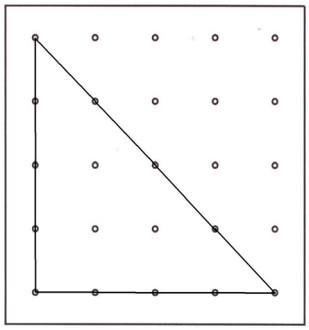

3.

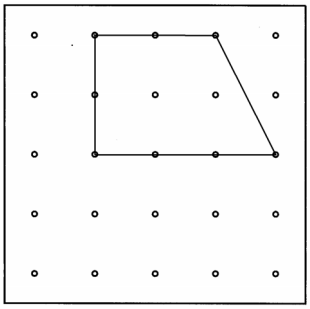

4. Bonus Problem
Try this challenge! Make a shape that has **three sides** with **one right angle** and **two acute angles**. First make it on your geoboard, and then on your recording sheet.

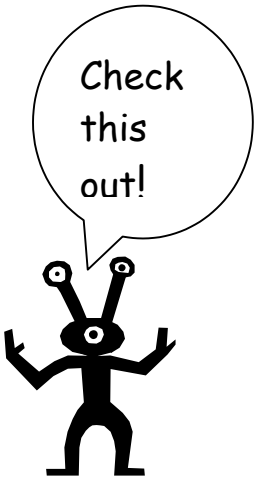

Right angles

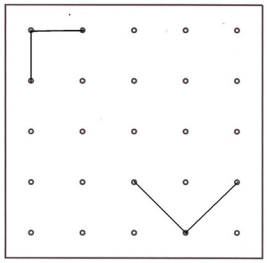

Less than right angles (acute)

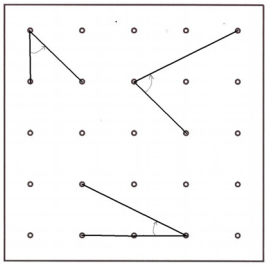

© 2003 Pieces of Learning